SUMA DE HELADOS

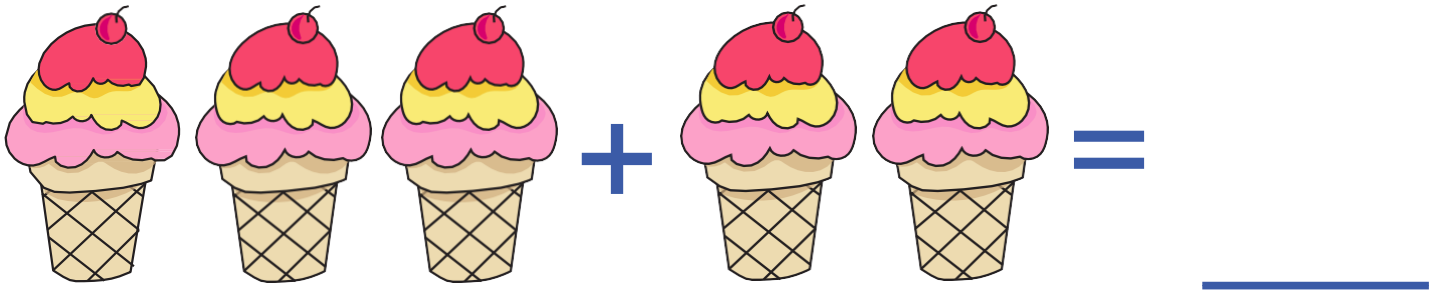

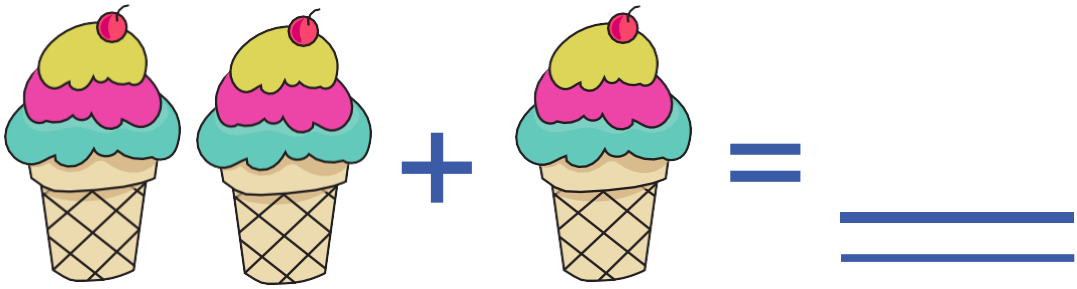

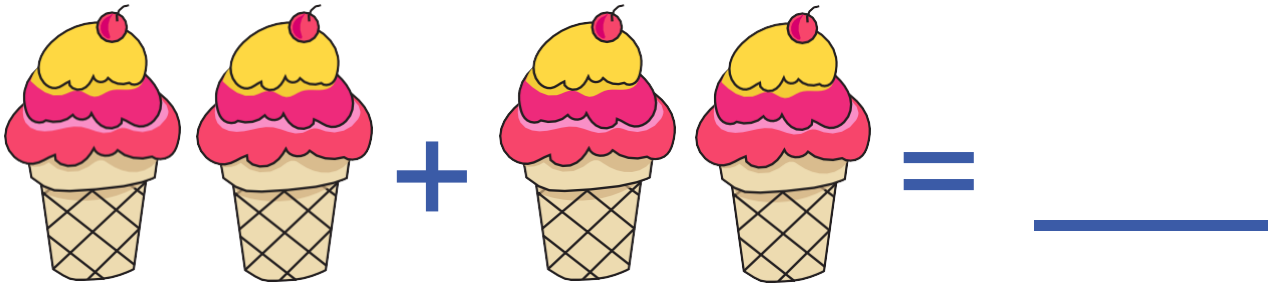

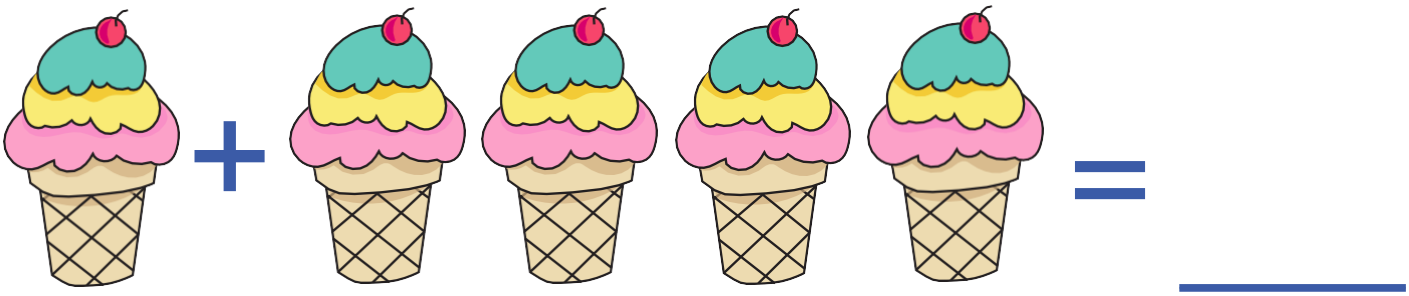

Suma los helados y escribe tu respuesta.

baby alive